Dividing Unit Fractions with a Numberline

Name:

Use the numberline to solve each problem. The first is marked for you.

1)

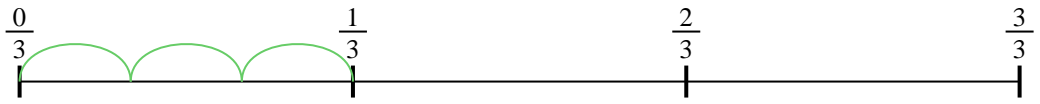

$\frac{1}{3} \div 3$

2)

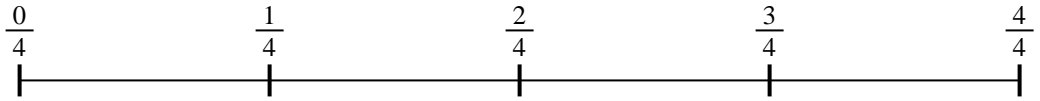

$\frac{1}{4} \div 2$

3)

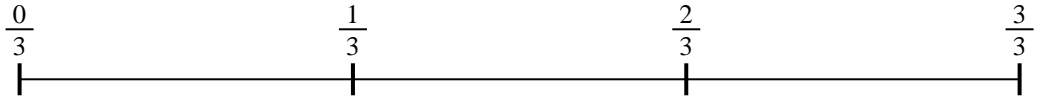

$\frac{1}{3} \div 6$

4)

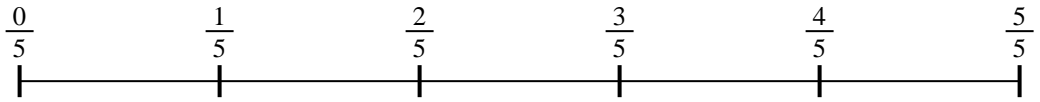

$\frac{1}{5} \div 5$

5)

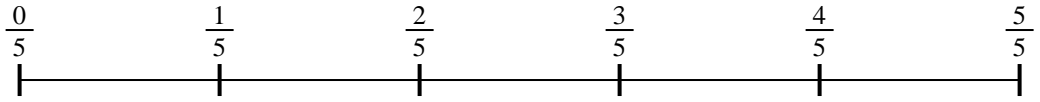

$\frac{1}{5} \div 3$

6)

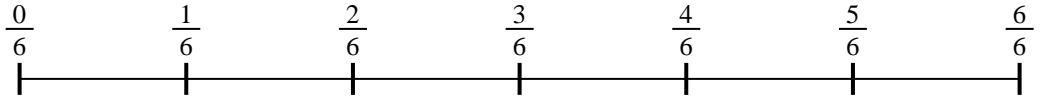

$\frac{1}{6} \div 5$

7)

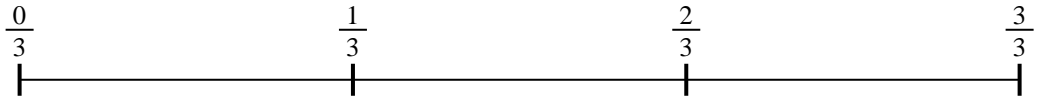

$\frac{1}{3} \div 4$

8)

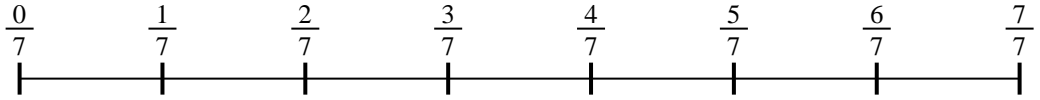

$\frac{1}{7} \div 2$

9)

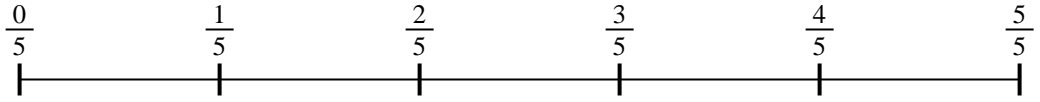

$\frac{1}{5} \div 4$

Answers

1. _____
2. _____
3. _____
4. _____
5. _____
6. _____
7. _____
8. _____
9. _____

1-9	89	78	67	56	44	33	22	11	0

Dividing Unit Fractions with a Numberline Name: **Answer Key**

Use the numberline to solve each problem. The first is marked for you.

1)

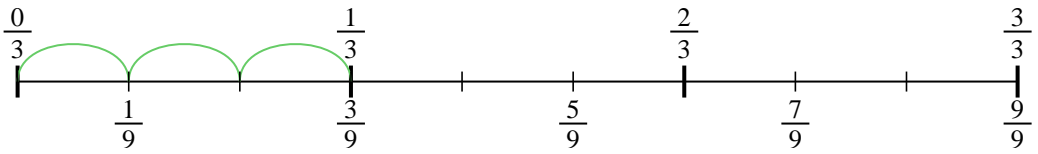

$\frac{1}{3} \div 3$

2)

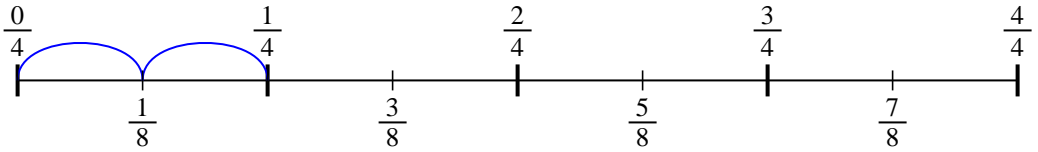

$\frac{1}{4} \div 2$

3)

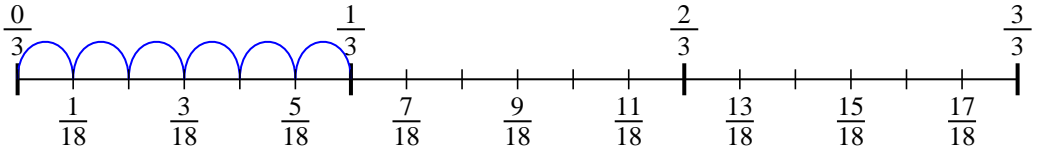

$\frac{1}{3} \div 6$

4)

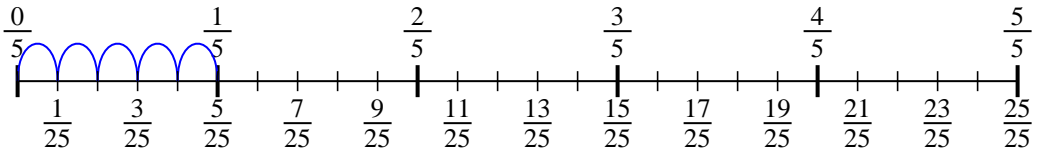

$\frac{1}{5} \div 5$

5)

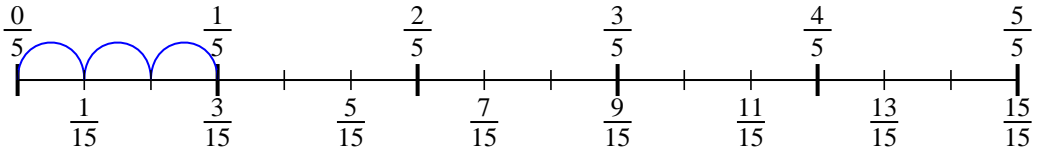

$\frac{1}{5} \div 3$

6)

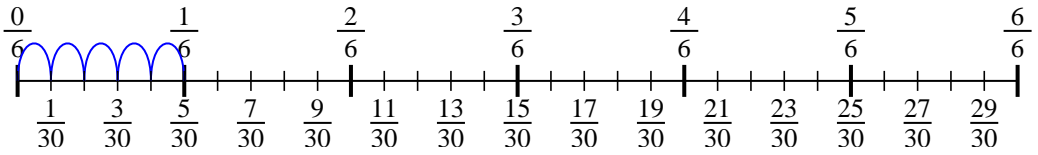

$\frac{1}{6} \div 5$

7)

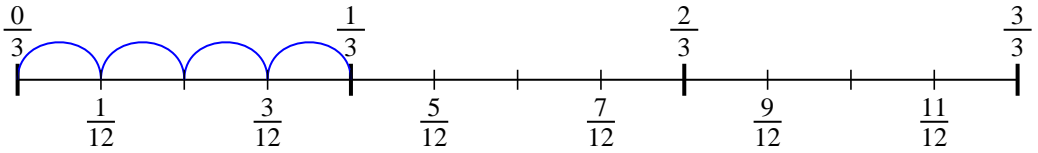

$\frac{1}{3} \div 4$

8)

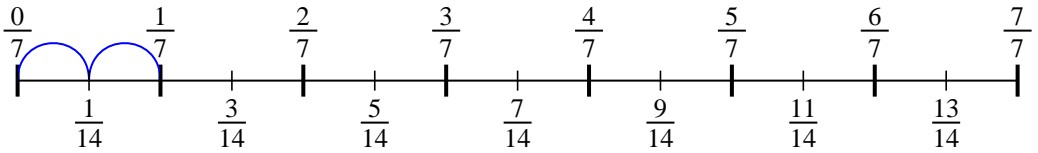

$\frac{1}{7} \div 2$

9)

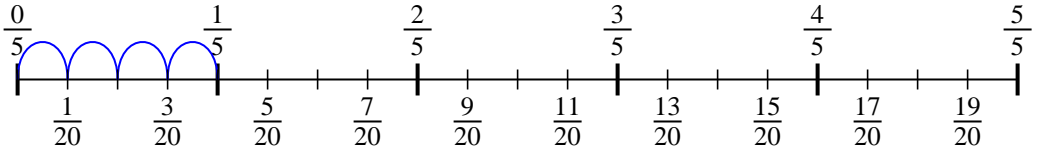

$\frac{1}{5} \div 4$

Answers

1. $\frac{1}{9}$
2. $\frac{1}{8}$
3. $\frac{1}{18}$
4. $\frac{1}{25}$
5. $\frac{1}{15}$
6. $\frac{1}{30}$
7. $\frac{1}{12}$
8. $\frac{1}{14}$
9. $\frac{1}{20}$

1-9	89	78	67	56	44	33	22	11	0

Dividing Unit Fractions with a Numberline Name:

Use the numberline to solve each problem. The first is marked for you.

$1/15$	$1/25$	$1/9$	$1/12$
$1/14$	$1/8$	$1/30$	$1/18$
$1/20$			

1)

2)

3)

4)

5)

6)

7)

8)

9)

Answers

1. _____
2. _____
3. _____
4. _____
5. _____
6. _____
7. _____
8. _____
9. _____

1-9	89	78	67	56	44	33	22	11	0

Dividing Unit Fractions with a Numberline

Name:

Use the numberline to solve each problem. The first is marked for you.

1)

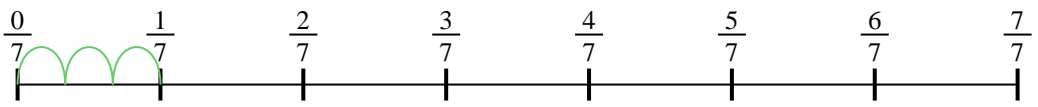

$\frac{1}{7} \div 3$

2)

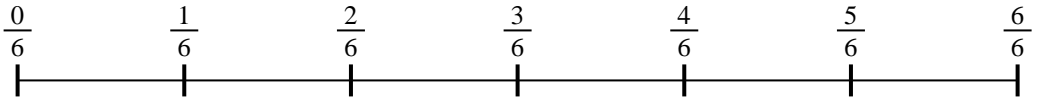

$\frac{1}{6} \div 5$

3)

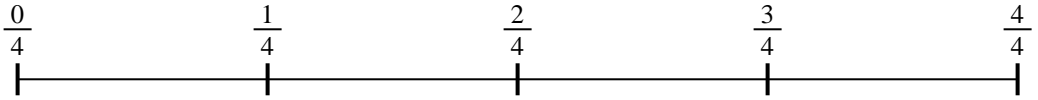

$\frac{1}{4} \div 3$

4)

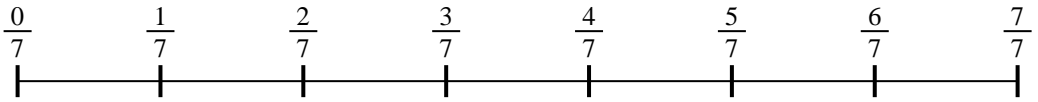

$\frac{1}{7} \div 2$

5)

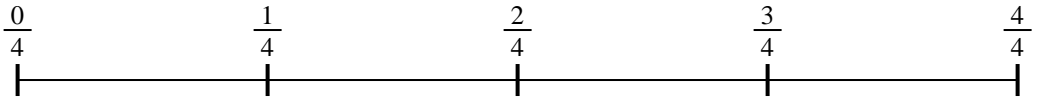

$\frac{1}{4} \div 5$

6)

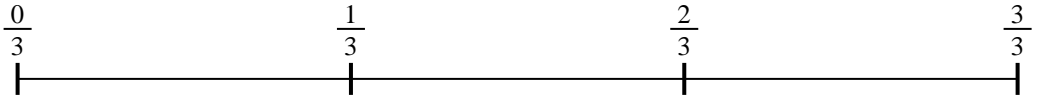

$\frac{1}{3} \div 6$

7)

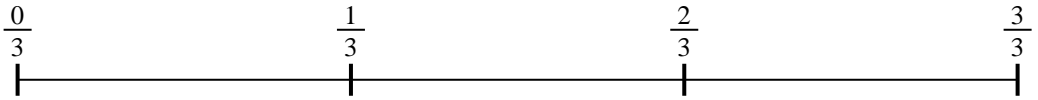

$\frac{1}{3} \div 4$

8)

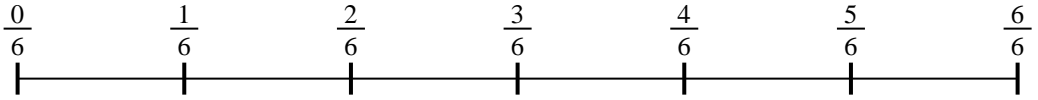

$\frac{1}{6} \div 3$

9)

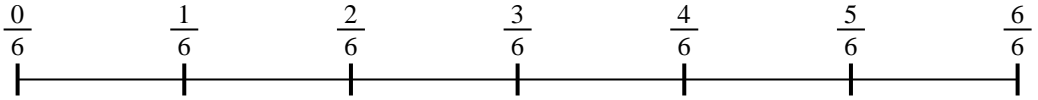

$\frac{1}{6} \div 2$

Answers

1. _____
2. _____
3. _____
4. _____
5. _____
6. _____
7. _____
8. _____
9. _____

1-9	89	78	67	56	44	33	22	11	0

Dividing Unit Fractions with a Numberline Name: **Answer Key**

Use the numberline to solve each problem. The first is marked for you.

1)

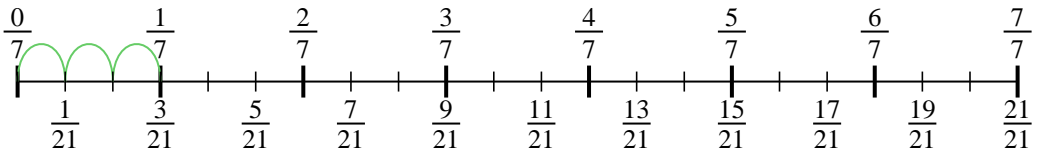

$\frac{1}{7} \div 3$

2)

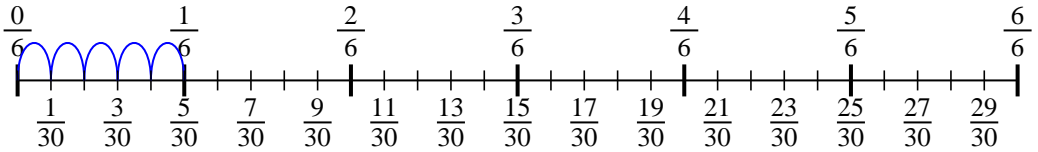

$\frac{1}{6} \div 5$

3)

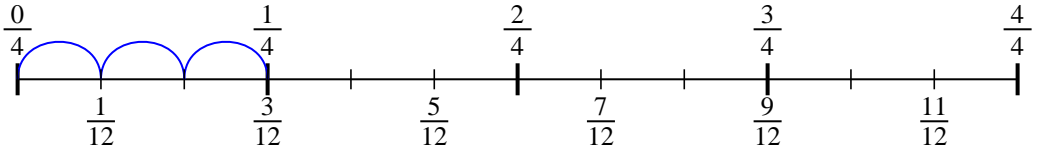

$\frac{1}{4} \div 3$

4)

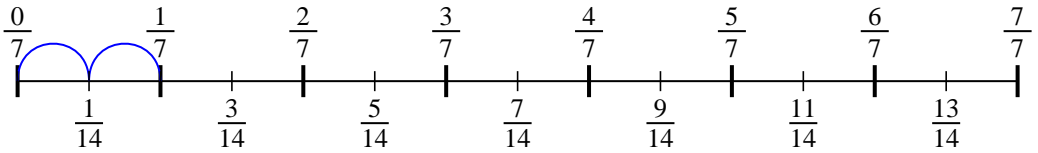

$\frac{1}{7} \div 2$

5)

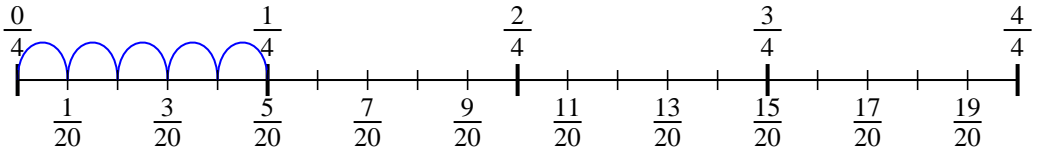

$\frac{1}{4} \div 5$

6)

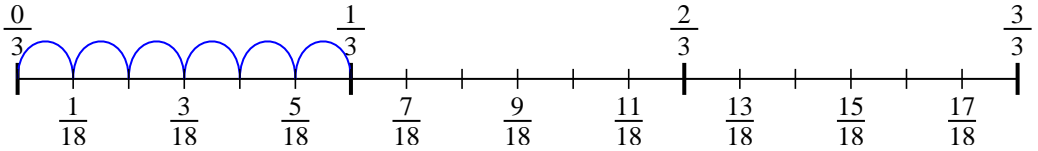

$\frac{1}{3} \div 6$

7)

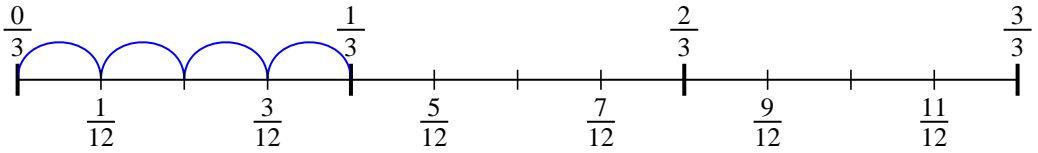

$\frac{1}{3} \div 4$

8)

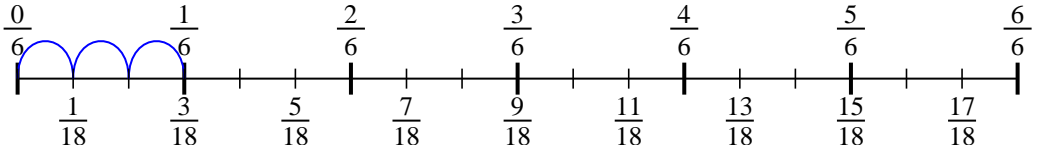

$\frac{1}{6} \div 3$

9)

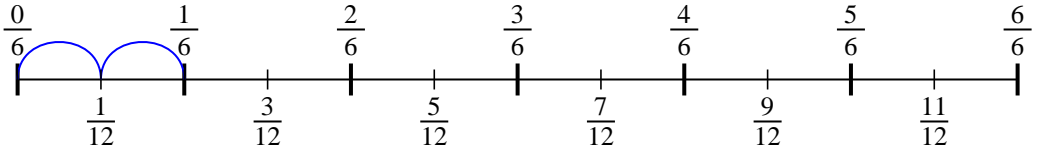

$\frac{1}{6} \div 2$

Answers

1. $\frac{1}{21}$
2. $\frac{1}{30}$
3. $\frac{1}{12}$
4. $\frac{1}{14}$
5. $\frac{1}{20}$
6. $\frac{1}{18}$
7. $\frac{1}{12}$
8. $\frac{1}{18}$
9. $\frac{1}{12}$

1-9	89	78	67	56	44	33	22	11	0

Dividing Unit Fractions with a Numberline Name:

Use the numberline to solve each problem. The first is marked for you.

$^1/_{30}$	$^1/_{12}$	$^1/_{12}$	$^1/_{20}$
$^1/_{21}$	$^1/_{18}$	$^1/_{18}$	$^1/_{12}$
$^1/_{14}$			

1)

2)

3)

4)

5)

6)

7)

8)

9)

Answers

1. _____
2. _____
3. _____
4. _____
5. _____
6. _____
7. _____
8. _____
9. _____

1-9	89	78	67	56	44	33	22	11	0

Dividing Unit Fractions with a Numberline Name:

Use the numberline to solve each problem. The first is marked for you.

1)

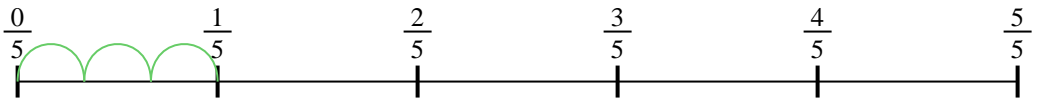

$\frac{1}{5} \div 3$

2)

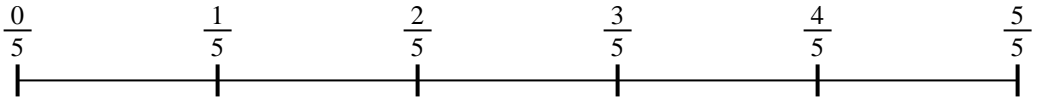

$\frac{1}{5} \div 2$

3)

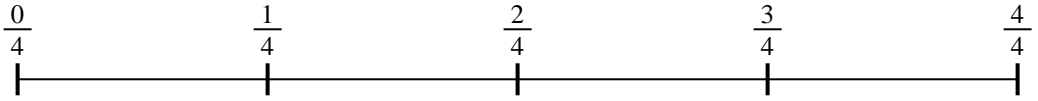

$\frac{1}{4} \div 3$

4)

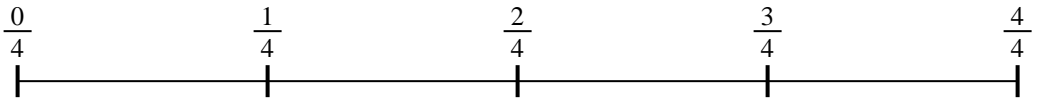

$\frac{1}{4} \div 4$

5)

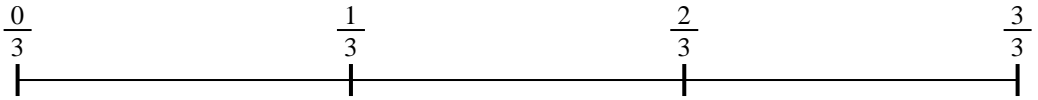

$\frac{1}{3} \div 4$

6)

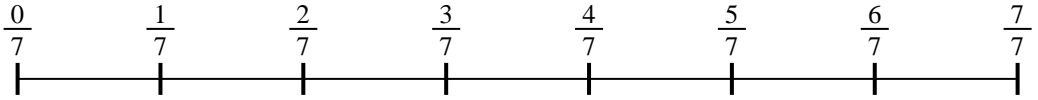

$\frac{1}{7} \div 6$

7)

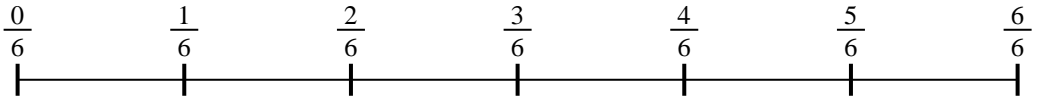

$\frac{1}{6} \div 4$

8)

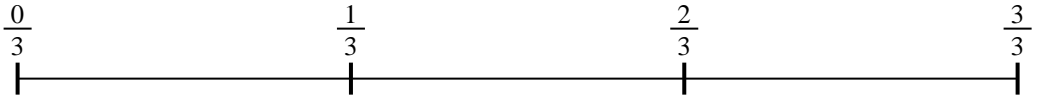

$\frac{1}{3} \div 6$

9)

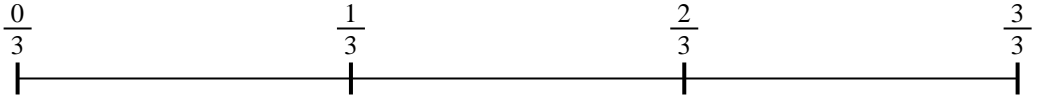

$\frac{1}{3} \div 2$

Answers

1. _____
2. _____
3. _____
4. _____
5. _____
6. _____
7. _____
8. _____
9. _____

1-9	89	78	67	56	44	33	22	11	0

Dividing Unit Fractions with a Numberline Name: **Answer Key**

Use the numberline to solve each problem. The first is marked for you.

1)

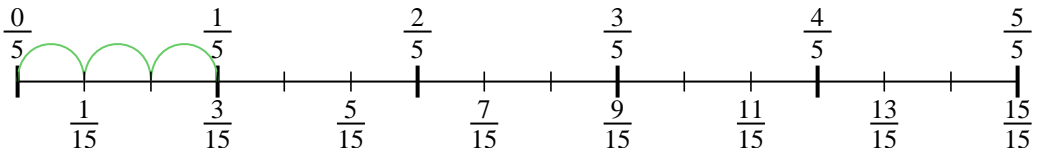

$\frac{1}{5} \div 3$

2)

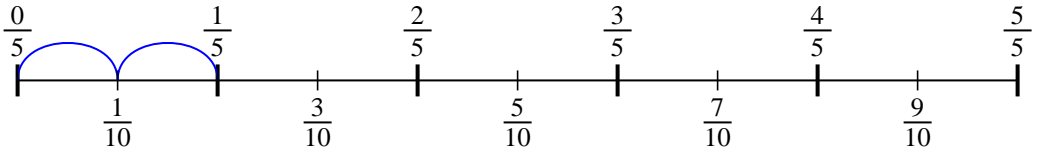

$\frac{1}{5} \div 2$

3)

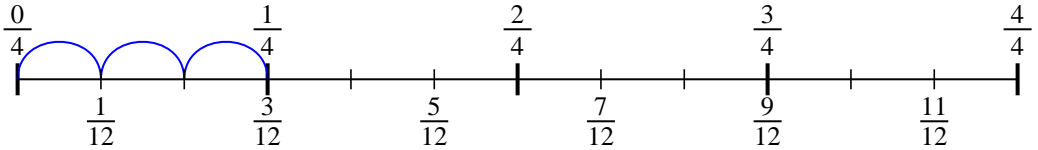

$\frac{1}{4} \div 3$

4)

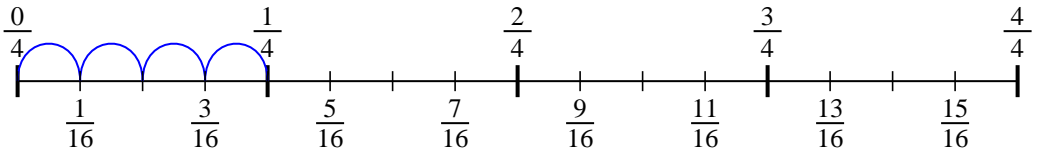

$\frac{1}{4} \div 4$

5)

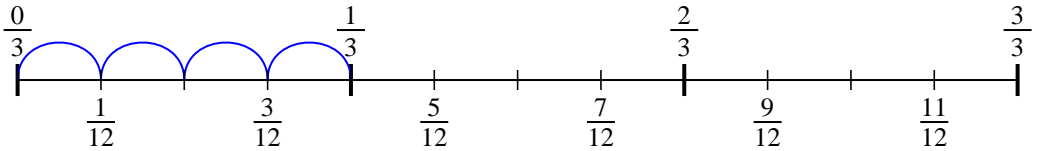

$\frac{1}{3} \div 4$

6)

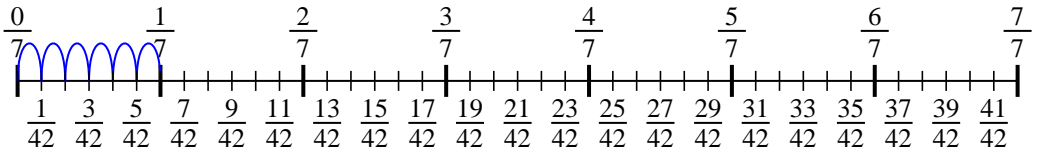

$\frac{1}{7} \div 6$

7)

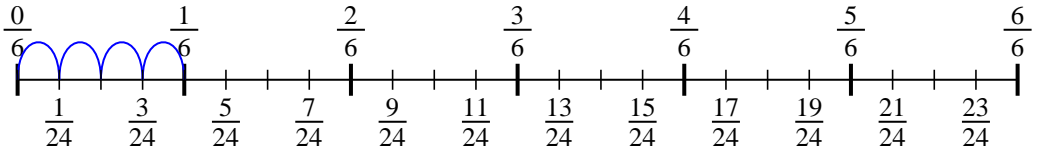

$\frac{1}{6} \div 4$

8)

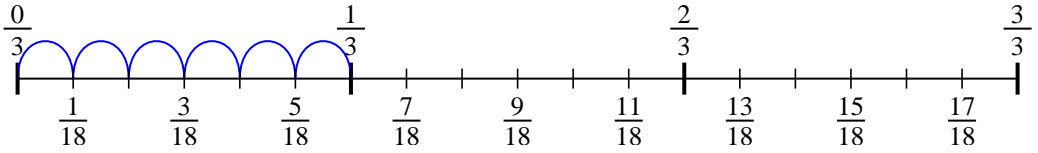

$\frac{1}{3} \div 6$

9)

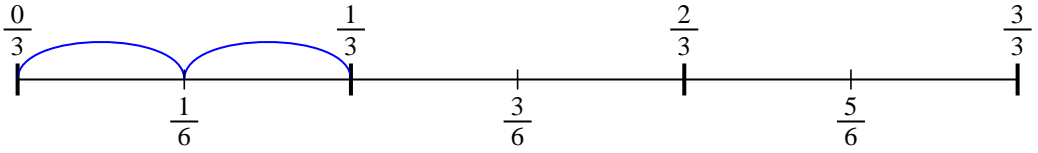

$\frac{1}{3} \div 2$

Answers

1. $\frac{1}{15}$
2. $\frac{1}{10}$
3. $\frac{1}{12}$
4. $\frac{1}{16}$
5. $\frac{1}{12}$
6. $\frac{1}{42}$
7. $\frac{1}{24}$
8. $\frac{1}{18}$
9. $\frac{1}{6}$

1-9	89	78	67	56	44	33	22	11	0

Dividing Unit Fractions with a Numberline Name:

Use the numberline to solve each problem. The first is marked for you.

$1/16$	$1/15$	$1/12$	$1/42$
$1/12$	$1/10$	$1/24$	$1/6$
$1/18$			

1)

2)

3)

4)

5)

6)

7)

8)

9)

Answers

1. _____
2. _____
3. _____
4. _____
5. _____
6. _____
7. _____
8. _____
9. _____

1-9	89	78	67	56	44	33	22	11	0

Dividing Unit Fractions with a Numberline Name:

Use the numberline to solve each problem. The first is marked for you.

1)

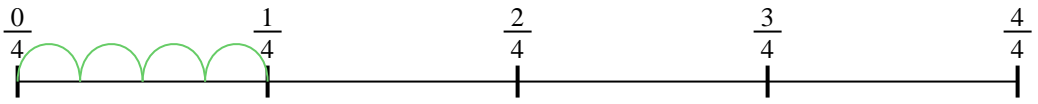

$\frac{1}{4} \div 4$

2)

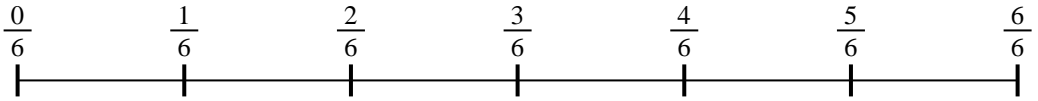

$\frac{1}{6} \div 3$

3)

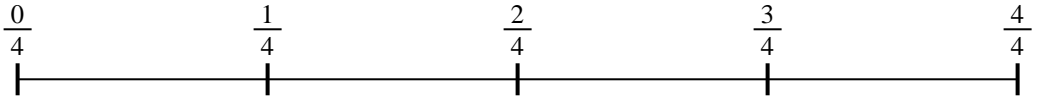

$\frac{1}{4} \div 5$

4)

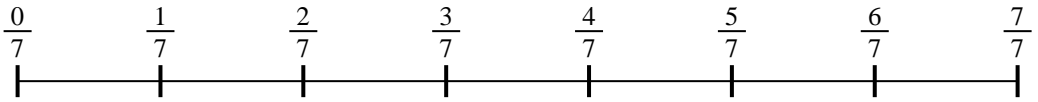

$\frac{1}{7} \div 3$

5)

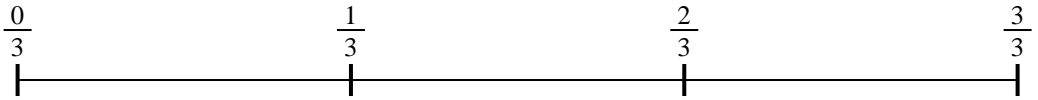

$\frac{1}{3} \div 3$

6)

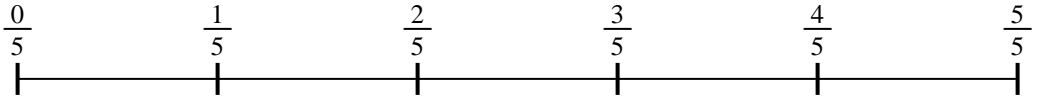

$\frac{1}{5} \div 5$

7)

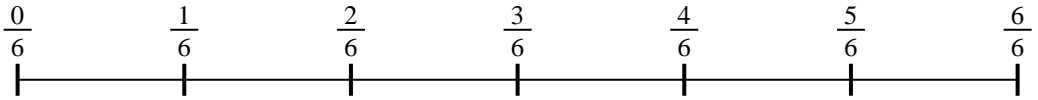

$\frac{1}{6} \div 4$

8)

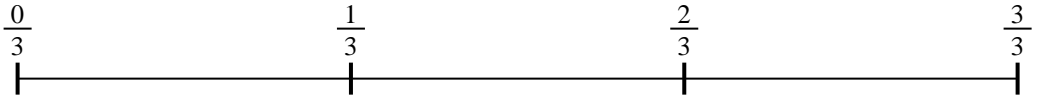

$\frac{1}{3} \div 5$

9)

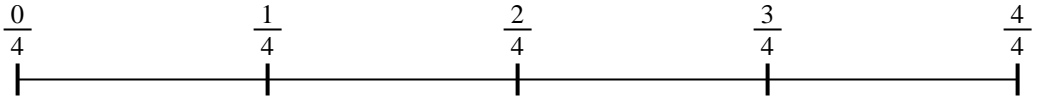

$\frac{1}{4} \div 6$

Answers

1. _____
2. _____
3. _____
4. _____
5. _____
6. _____
7. _____
8. _____
9. _____

1-9	89	78	67	56	44	33	22	11	0

Dividing Unit Fractions with a Numberline Name: **Answer Key**

Use the numberline to solve each problem. The first is marked for you.

1)

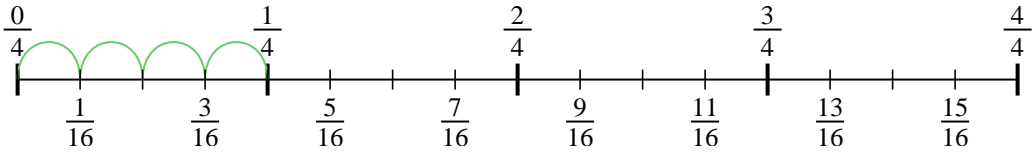

$\frac{1}{4} \div 4$

2)

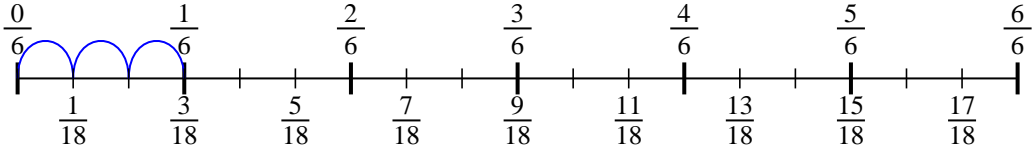

$\frac{1}{6} \div 3$

3)

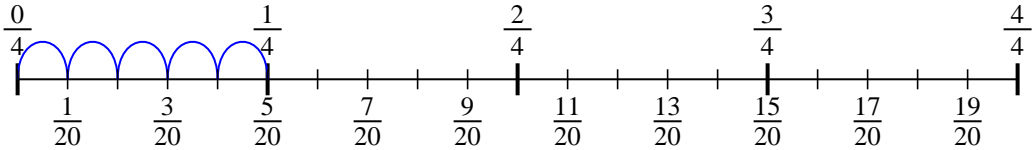

$\frac{1}{4} \div 5$

4)

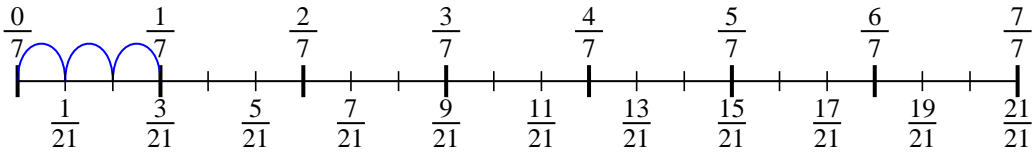

$\frac{1}{7} \div 3$

5)

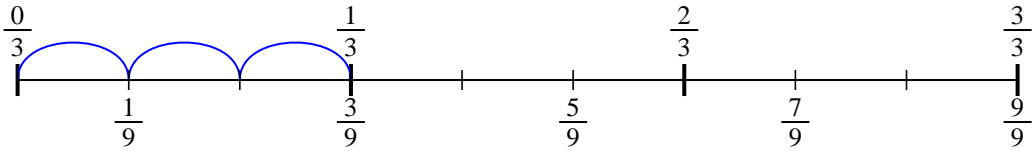

$\frac{1}{3} \div 3$

6)

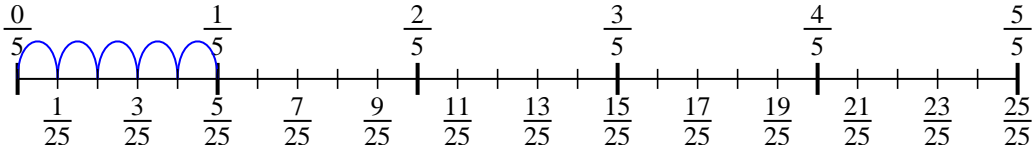

$\frac{1}{5} \div 5$

7)

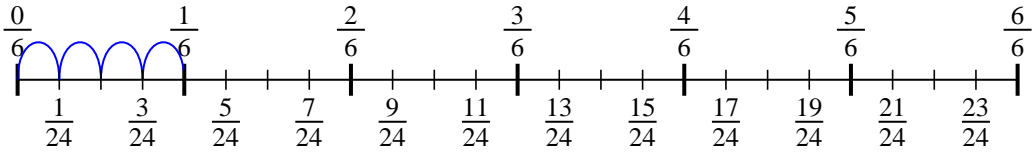

$\frac{1}{6} \div 4$

8)

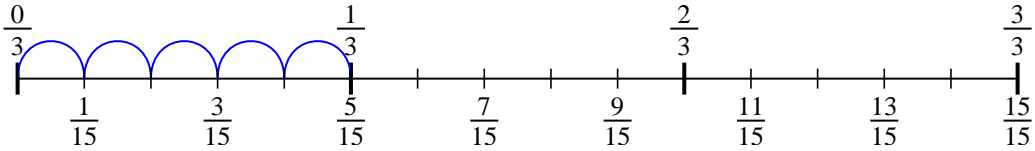

$\frac{1}{3} \div 5$

9)

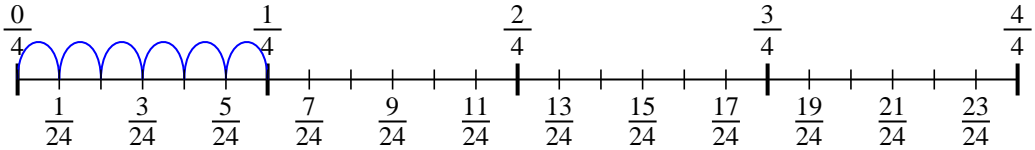

$\frac{1}{4} \div 6$

Answers

1. $\frac{1}{16}$
2. $\frac{1}{18}$
3. $\frac{1}{20}$
4. $\frac{1}{21}$
5. $\frac{1}{9}$
6. $\frac{1}{25}$
7. $\frac{1}{24}$
8. $\frac{1}{15}$
9. $\frac{1}{24}$

1-9	89	78	67	56	44	33	22	11	0

Dividing Unit Fractions with a Numberline Name:

Use the numberline to solve each problem. The first is marked for you.

$^1/_{21}$	$^1/_{9}$	$^1/_{20}$	$^1/_{24}$
$^1/_{25}$	$^1/_{24}$	$^1/_{18}$	$^1/_{16}$
$^1/_{15}$			

1)

2)

3)

4)

5)

6)

7)

8)

9)

Answers

1. _____
2. _____
3. _____
4. _____
5. _____
6. _____
7. _____
8. _____
9. _____

1-9	89	78	67	56	44	33	22	11	0

Dividing Unit Fractions with a Numberline

Name:

Use the numberline to solve each problem. The first is marked for you.

1)

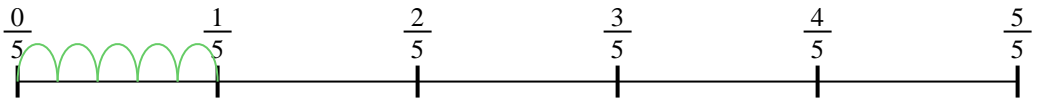

$\frac{1}{5} \div 5$

2)

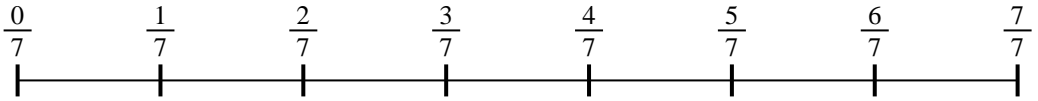

$\frac{1}{7} \div 3$

3)

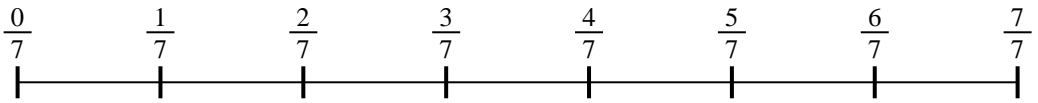

$\frac{1}{7} \div 2$

4)

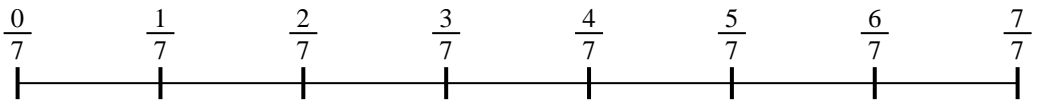

$\frac{1}{7} \div 5$

5)

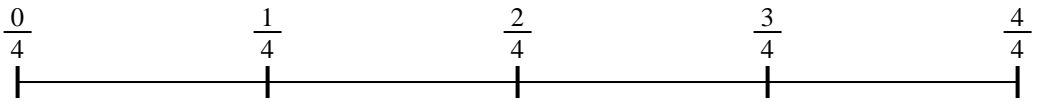

$\frac{1}{4} \div 6$

6)

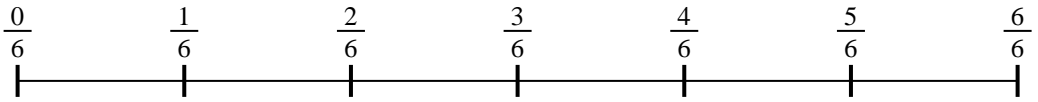

$\frac{1}{6} \div 3$

7)

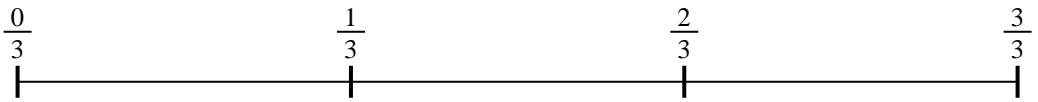

$\frac{1}{3} \div 6$

8)

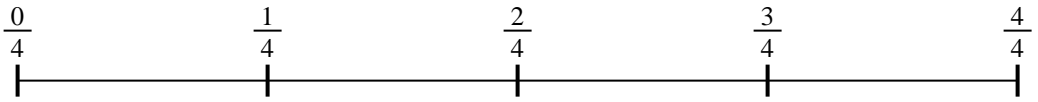

$\frac{1}{4} \div 3$

9)

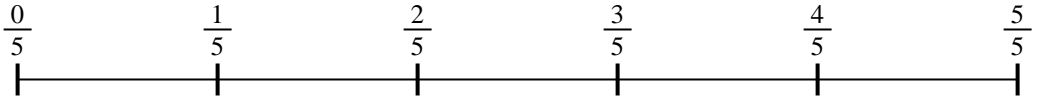

$\frac{1}{5} \div 2$

Answers

1. _____
2. _____
3. _____
4. _____
5. _____
6. _____
7. _____
8. _____
9. _____

1-9	89	78	67	56	44	33	22	11	0

Dividing Unit Fractions with a Numberline Name: **Answer Key**

Use the numberline to solve each problem. The first is marked for you.

1)

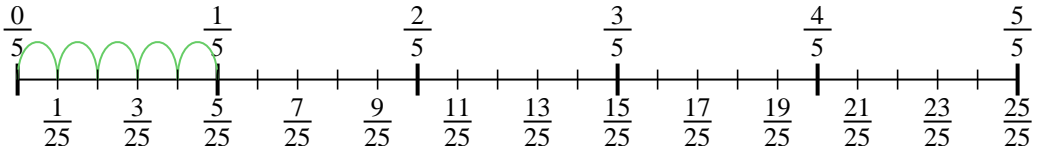

$\frac{1}{5} \div 5$

2)

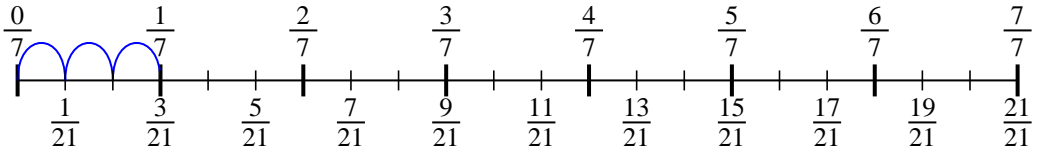

$\frac{1}{7} \div 3$

3)

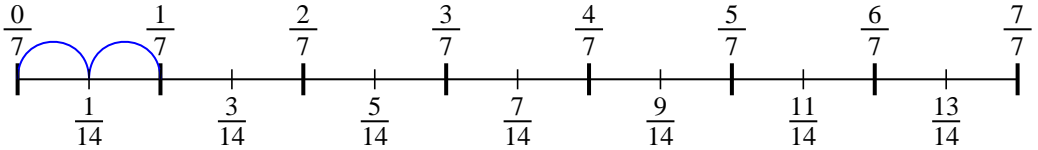

$\frac{1}{7} \div 2$

4)

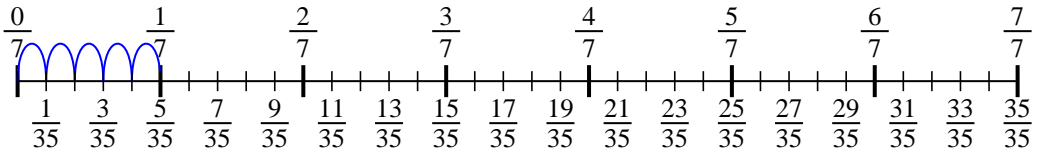

$\frac{1}{7} \div 5$

5)

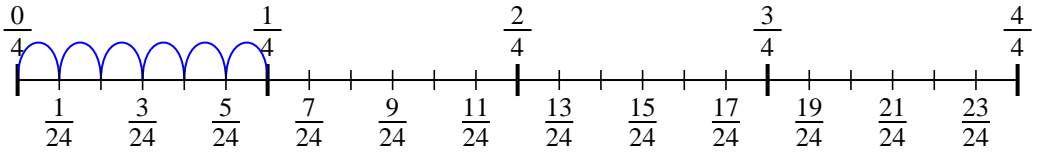

$\frac{1}{4} \div 6$

6)

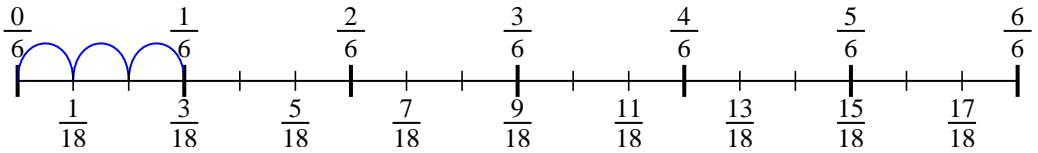

$\frac{1}{6} \div 3$

7)

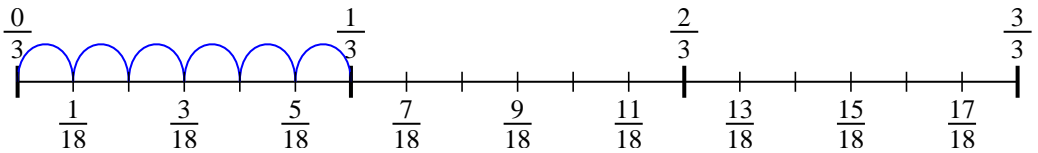

$\frac{1}{3} \div 6$

8)

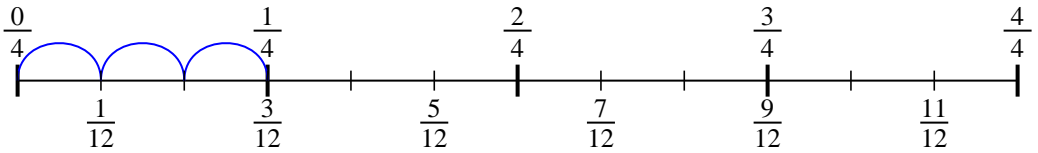

$\frac{1}{4} \div 3$

9)

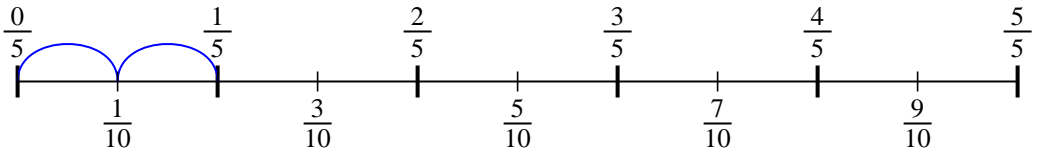

$\frac{1}{5} \div 2$

Answers

1. $\frac{1}{25}$
2. $\frac{1}{21}$
3. $\frac{1}{14}$
4. $\frac{1}{35}$
5. $\frac{1}{24}$
6. $\frac{1}{18}$
7. $\frac{1}{18}$
8. $\frac{1}{12}$
9. $\frac{1}{10}$

1-9	89	78	67	56	44	33	22	11	0

Dividing Unit Fractions with a Numberline Name:

Use the numberline to solve each problem. The first is marked for you.

$^1/_{18}$	$^1/_{35}$	$^1/_{12}$	$^1/_{21}$
$^1/_{18}$	$^1/_{14}$	$^1/_{10}$	$^1/_{25}$
$^1/_{24}$			

1)

2)

3)

4)

5)

6)

7)

8)

9)

Answers

1. _____
2. _____
3. _____
4. _____
5. _____
6. _____
7. _____
8. _____
9. _____

1-9	89	78	67	56	44	33	22	11	0

Dividing Unit Fractions with a Numberline Name:

Use the numberline to solve each problem. The first is marked for you.

1)

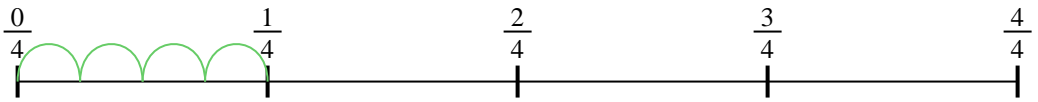

$\frac{1}{4} \div 4$

2)

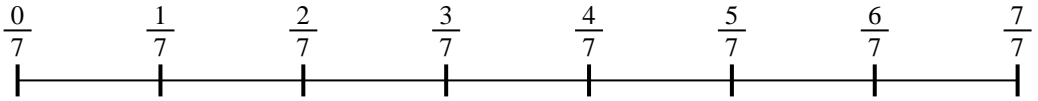

$\frac{1}{7} \div 6$

3)

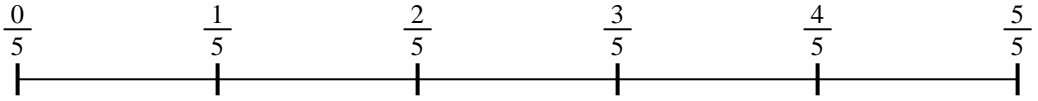

$\frac{1}{5} \div 5$

4)

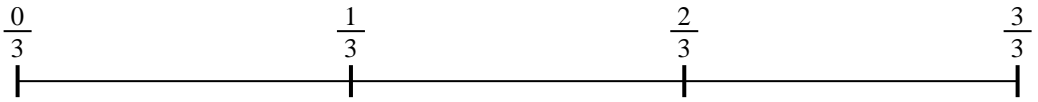

$\frac{1}{3} \div 3$

5)

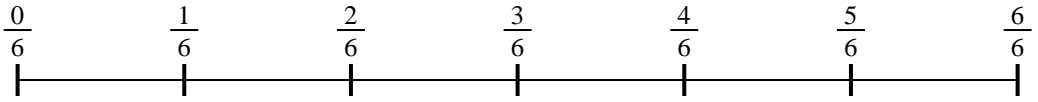

$\frac{1}{6} \div 6$

6)

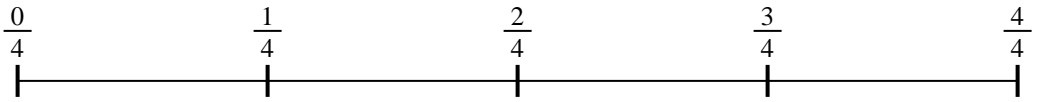

$\frac{1}{4} \div 5$

7)

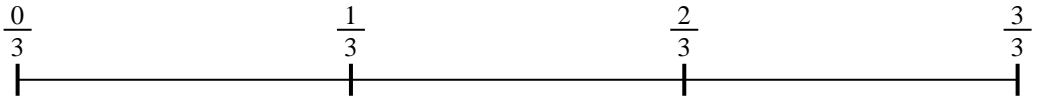

$\frac{1}{3} \div 6$

8)

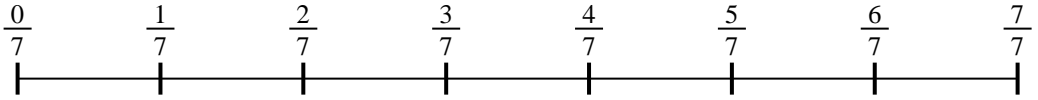

$\frac{1}{7} \div 2$

9)

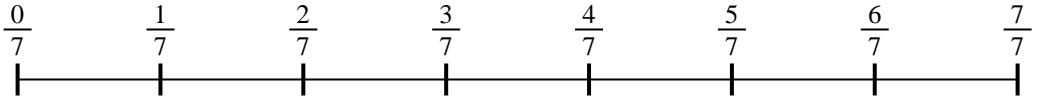

$\frac{1}{7} \div 3$

Answers

1. _____
2. _____
3. _____
4. _____
5. _____
6. _____
7. _____
8. _____
9. _____

1-9	89	78	67	56	44	33	22	11	0

Dividing Unit Fractions with a Numberline Name: **Answer Key**

Use the numberline to solve each problem. The first is marked for you.

1)

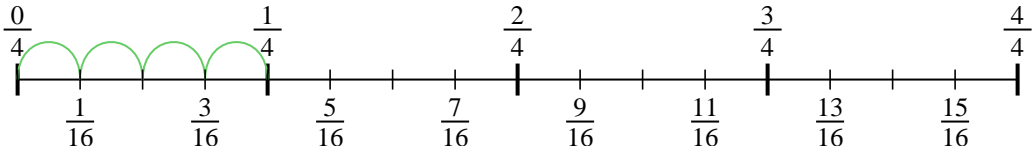

$\frac{1}{4} \div 4$

2)

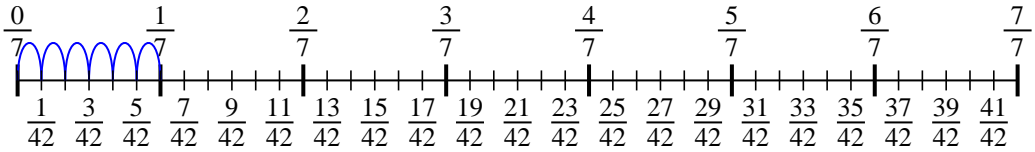

$\frac{1}{7} \div 6$

3)

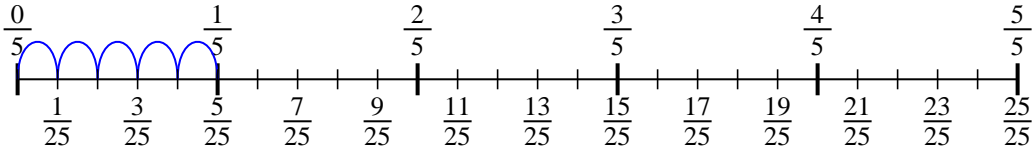

$\frac{1}{5} \div 5$

4)

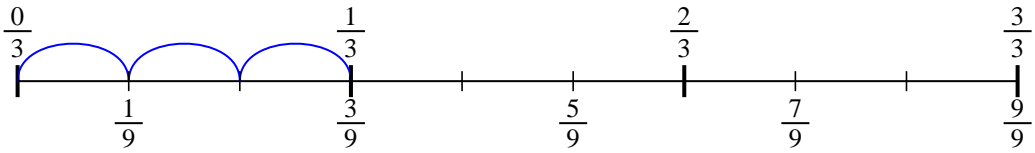

$\frac{1}{3} \div 3$

5)

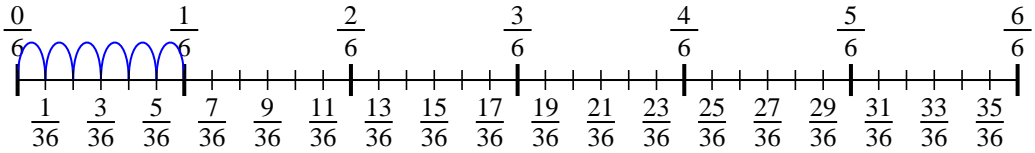

$\frac{1}{6} \div 6$

6)

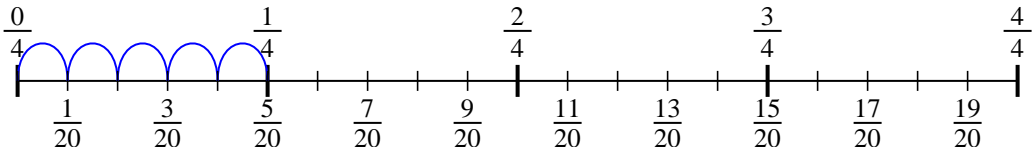

$\frac{1}{4} \div 5$

7)

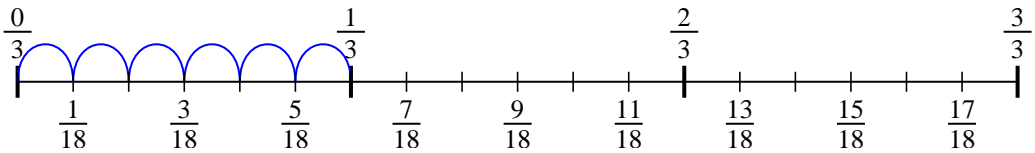

$\frac{1}{3} \div 6$

8)

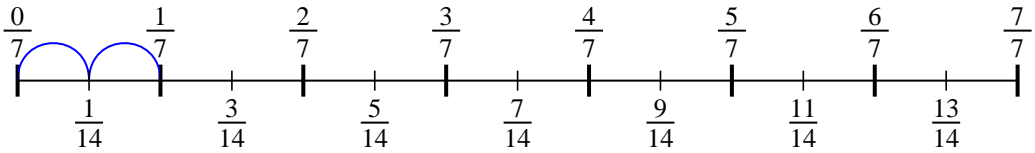

$\frac{1}{7} \div 2$

9)

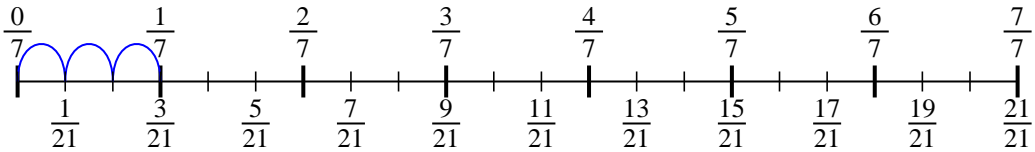

$\frac{1}{7} \div 3$

Answers

1. $\frac{1}{16}$
2. $\frac{1}{42}$
3. $\frac{1}{25}$
4. $\frac{1}{9}$
5. $\frac{1}{36}$
6. $\frac{1}{20}$
7. $\frac{1}{18}$
8. $\frac{1}{14}$
9. $\frac{1}{21}$

1-9	89	78	67	56	44	33	22	11	0

Dividing Unit Fractions with a Numberline Name:

Use the numberline to solve each problem. The first is marked for you.

$1/42$	$1/20$	$1/14$	$1/21$
$1/36$	$1/25$	$1/16$	$1/9$
$1/18$			

1)

2)

3)

4)

5)

6)

7)

8)

9)

Answers

1. _____
2. _____
3. _____
4. _____
5. _____
6. _____
7. _____
8. _____
9. _____

1-9	89	78	67	56	44	33	22	11	0

Dividing Unit Fractions with a Numberline

Name:

Use the numberline to solve each problem. The first is marked for you.

1)

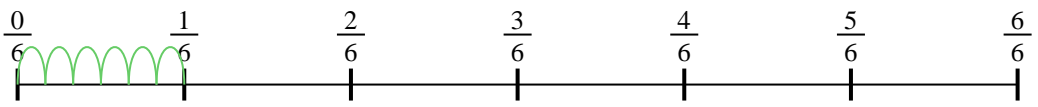

$\frac{1}{6} \div 6$

2)

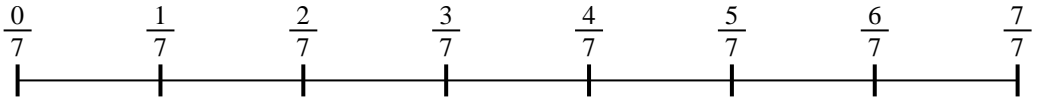

$\frac{1}{7} \div 3$

3)

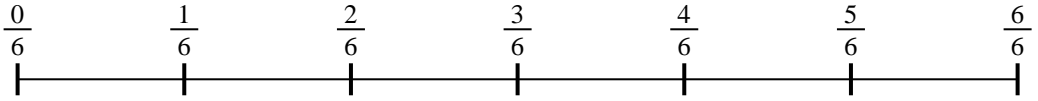

$\frac{1}{6} \div 4$

4)

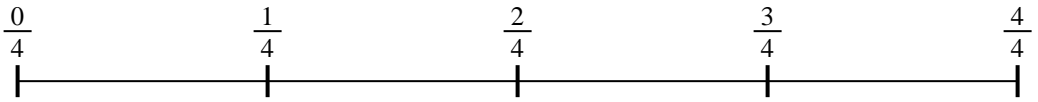

$\frac{1}{4} \div 6$

5)

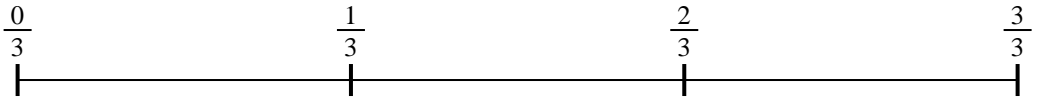

$\frac{1}{3} \div 4$

6)

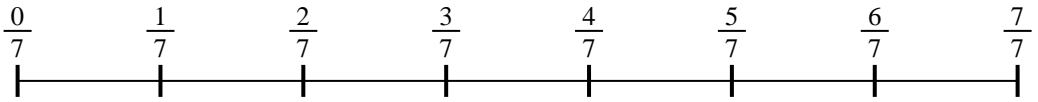

$\frac{1}{7} \div 6$

7)

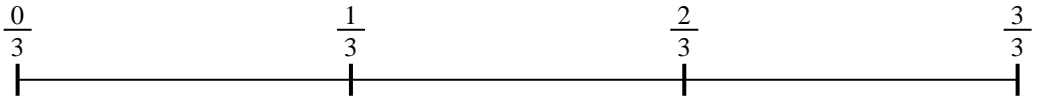

$\frac{1}{3} \div 2$

8)

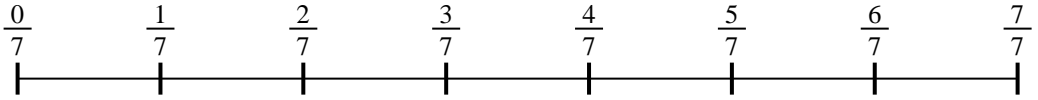

$\frac{1}{7} \div 5$

9)

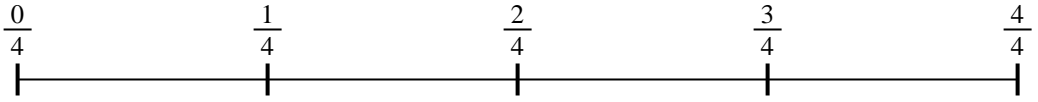

$\frac{1}{4} \div 5$

Answers

1. _____
2. _____
3. _____
4. _____
5. _____
6. _____
7. _____
8. _____
9. _____

1-9	89	78	67	56	44	33	22	11	0

Dividing Unit Fractions with a Numberline Name: **Answer Key**

Use the numberline to solve each problem. The first is marked for you.

1)

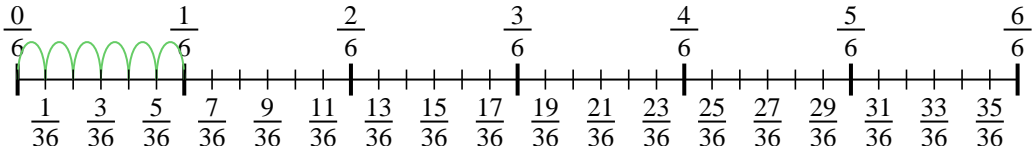

$\frac{1}{6} \div 6$

2)

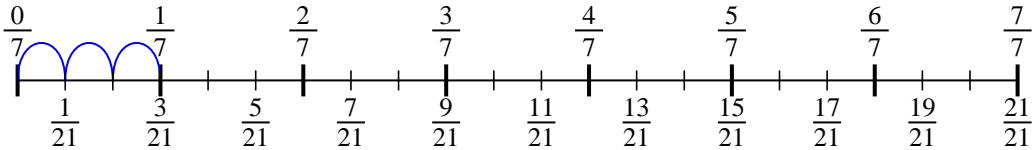

$\frac{1}{7} \div 3$

3)

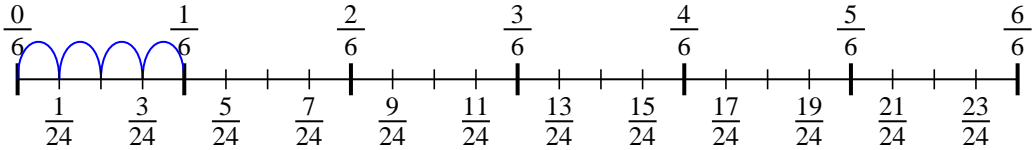

$\frac{1}{6} \div 4$

4)

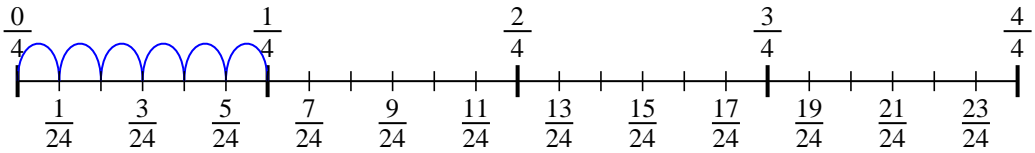

$\frac{1}{4} \div 6$

5)

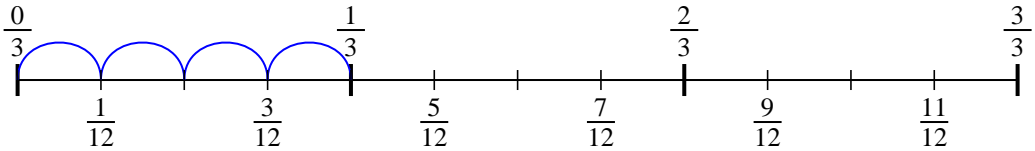

$\frac{1}{3} \div 4$

6)

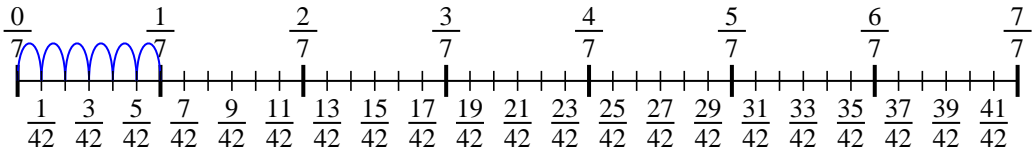

$\frac{1}{7} \div 6$

7)

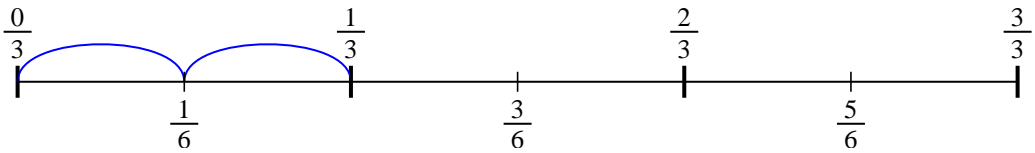

$\frac{1}{3} \div 2$

8)

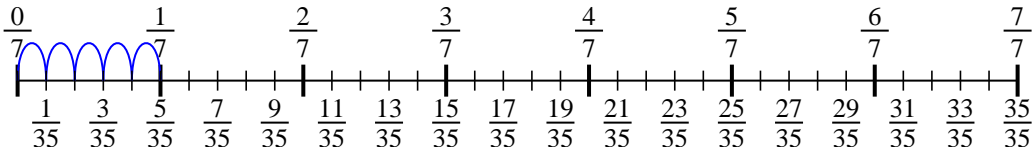

$\frac{1}{7} \div 5$

9)

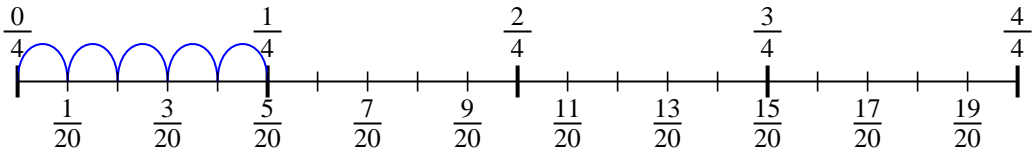

$\frac{1}{4} \div 5$

Answers

1. $\frac{1}{36}$
2. $\frac{1}{21}$
3. $\frac{1}{24}$
4. $\frac{1}{24}$
5. $\frac{1}{12}$
6. $\frac{1}{42}$
7. $\frac{1}{6}$
8. $\frac{1}{35}$
9. $\frac{1}{20}$

1-9	89	78	67	56	44	33	22	11	0

Dividing Unit Fractions with a Numberline Name:

Use the numberline to solve each problem. The first is marked for you.

$1/35$	$1/6$	$1/24$	$1/21$
$1/24$	$1/36$	$1/42$	$1/20$
$1/12$			

1)

2)

3)

4)

5)

6)

7)

8)

9)

Answers

1. _____
2. _____
3. _____
4. _____
5. _____
6. _____
7. _____
8. _____
9. _____

1-9	89	78	67	56	44	33	22	11	0

Dividing Unit Fractions with a Numberline

Name:

Use the numberline to solve each problem. The first is marked for you.

1)

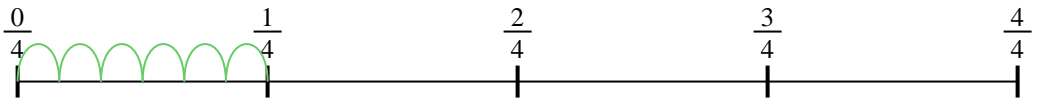

$\frac{1}{4} \div 6$

2)

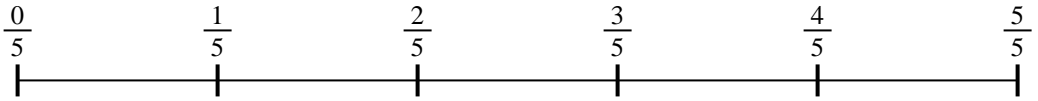

$\frac{1}{5} \div 2$

3)

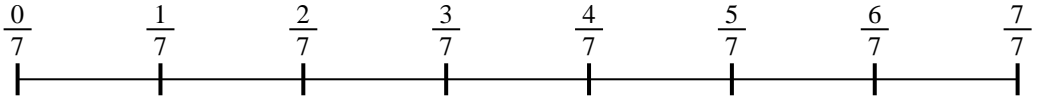

$\frac{1}{7} \div 5$

4)

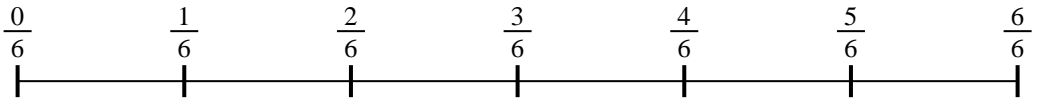

$\frac{1}{6} \div 5$

5)

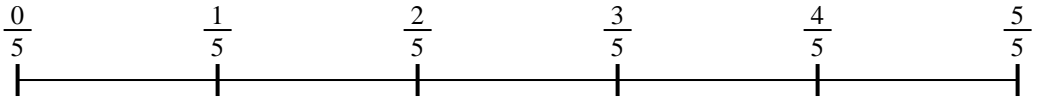

$\frac{1}{5} \div 6$

6)

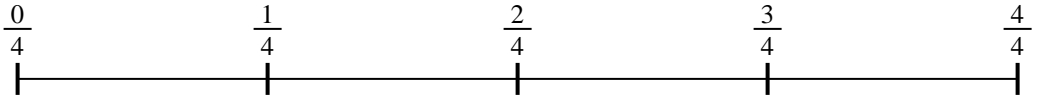

$\frac{1}{4} \div 5$

7)

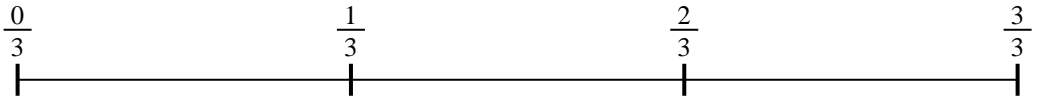

$\frac{1}{3} \div 3$

8)

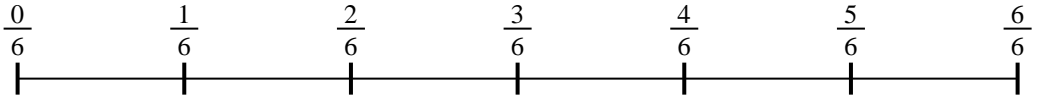

$\frac{1}{6} \div 6$

9)

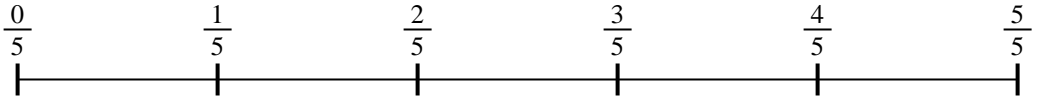

$\frac{1}{5} \div 3$

Answers

1. _____
2. _____
3. _____
4. _____
5. _____
6. _____
7. _____
8. _____
9. _____

1-9	89	78	67	56	44	33	22	11	0

Dividing Unit Fractions with a Numberline Name: **Answer Key**

Use the numberline to solve each problem. The first is marked for you.

1)

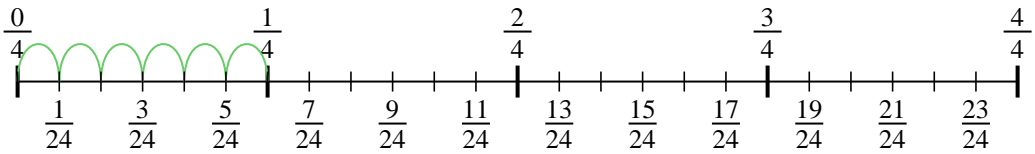

$\frac{1}{4} \div 6$

2)

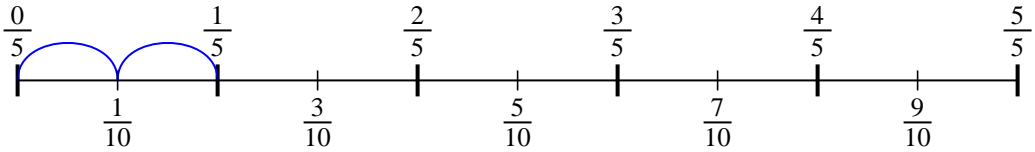

$\frac{1}{5} \div 2$

3)

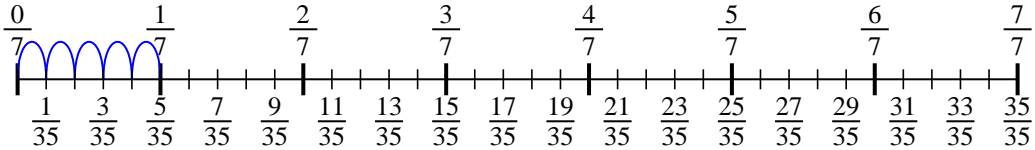

$\frac{1}{7} \div 5$

4)

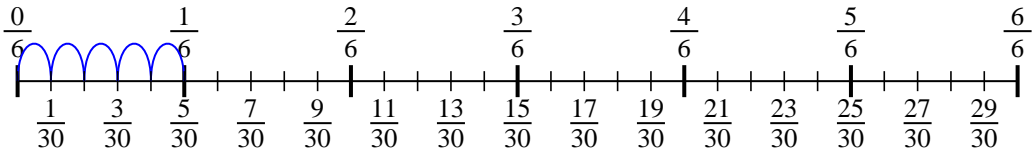

$\frac{1}{6} \div 5$

5)

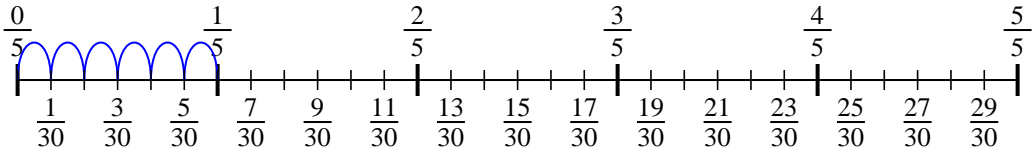

$\frac{1}{5} \div 6$

6)

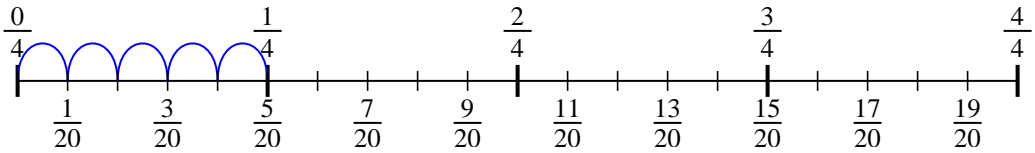

$\frac{1}{4} \div 5$

7)

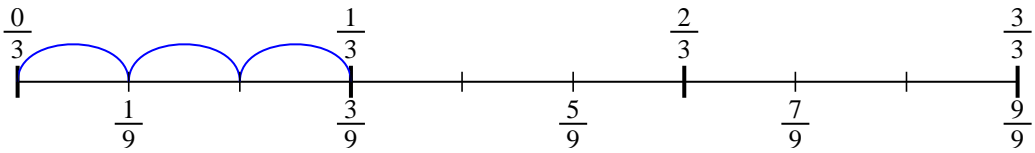

$\frac{1}{3} \div 3$

8)

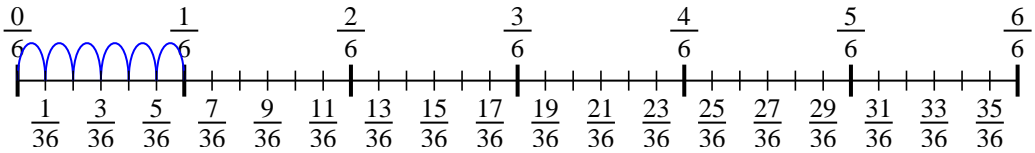

$\frac{1}{6} \div 6$

9)

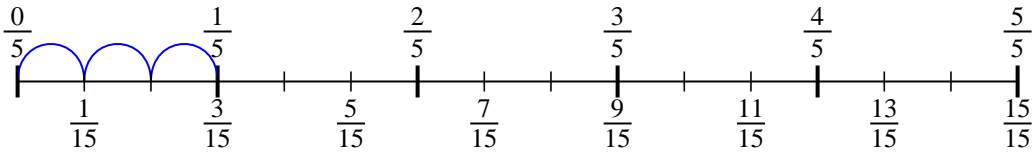

$\frac{1}{5} \div 3$

Answers

1. $\frac{1}{24}$
2. $\frac{1}{10}$
3. $\frac{1}{35}$
4. $\frac{1}{30}$
5. $\frac{1}{30}$
6. $\frac{1}{20}$
7. $\frac{1}{9}$
8. $\frac{1}{36}$
9. $\frac{1}{15}$

1-9	89	78	67	56	44	33	22	11	0

Dividing Unit Fractions with a Numberline Name:

Use the numberline to solve each problem. The first is marked for you.

$^1/_{30}$	$^1/_{36}$	$^1/_{20}$	$^1/_{9}$
$^1/_{15}$	$^1/_{24}$	$^1/_{30}$	$^1/_{35}$
$^1/_{10}$			

1)

2)

3)

4)

5)

6)

7)

8)

9)

Answers

1. _____
2. _____
3. _____
4. _____
5. _____
6. _____
7. _____
8. _____
9. _____

1-9	89	78	67	56	44	33	22	11	0

Dividing Unit Fractions with a Numberline

Name:

Use the numberline to solve each problem. The first is marked for you.

1)

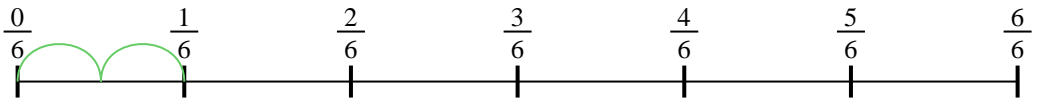

$\frac{1}{6} \div 2$

2)

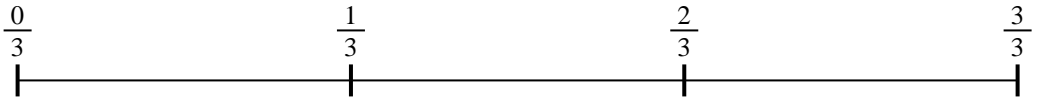

$\frac{1}{3} \div 5$

3)

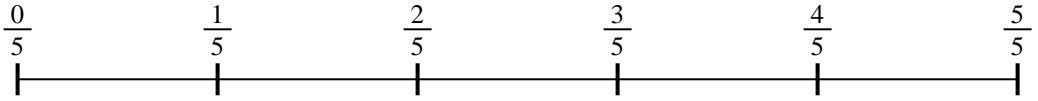

$\frac{1}{5} \div 3$

4)

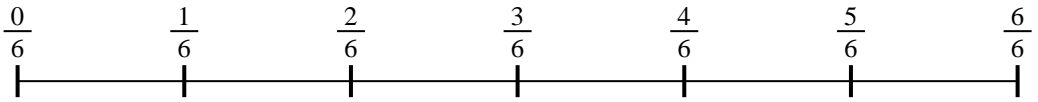

$\frac{1}{6} \div 6$

5)

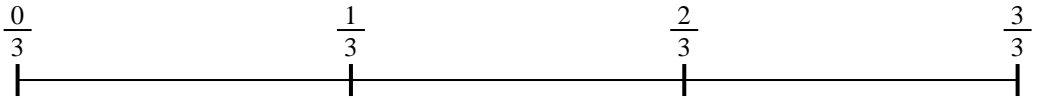

$\frac{1}{3} \div 4$

6)

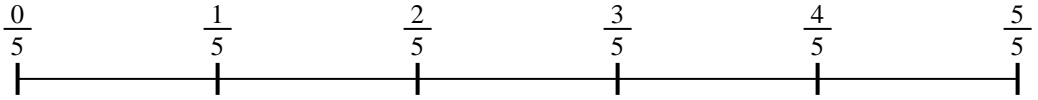

$\frac{1}{5} \div 2$

7)

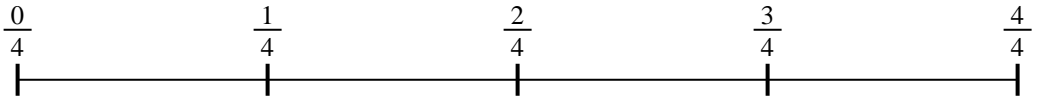

$\frac{1}{4} \div 4$

8)

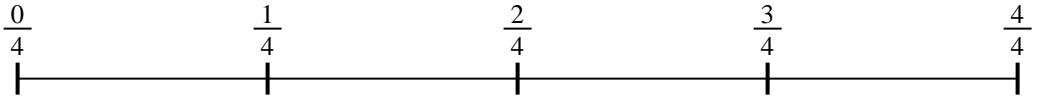

$\frac{1}{4} \div 3$

9)

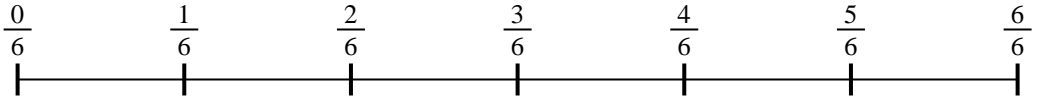

$\frac{1}{6} \div 5$

Answers

1. _____
2. _____
3. _____
4. _____
5. _____
6. _____
7. _____
8. _____
9. _____

1-9	89	78	67	56	44	33	22	11	0

Dividing Unit Fractions with a Numberline

Name: **Answer Key**

Use the numberline to solve each problem. The first is marked for you.

1)

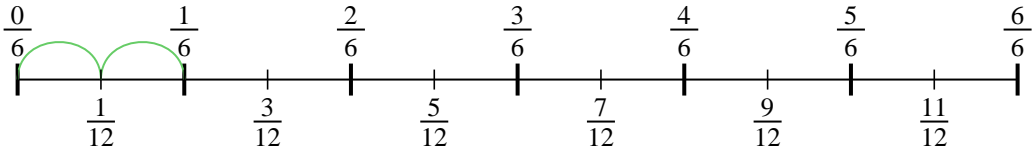

$\frac{1}{6} \div 2$

2)

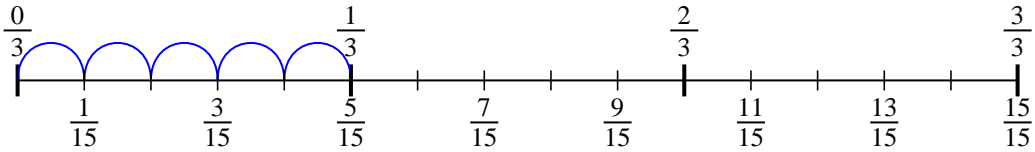

$\frac{1}{3} \div 5$

3)

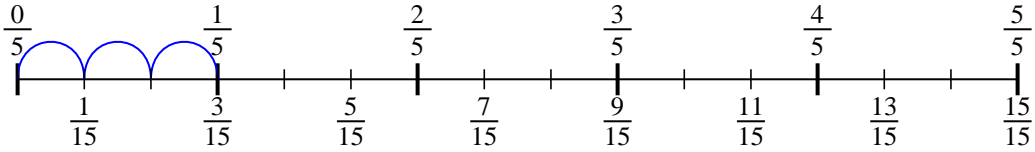

$\frac{1}{5} \div 3$

4)

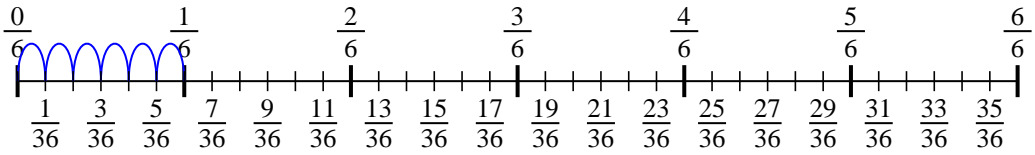

$\frac{1}{6} \div 6$

5)

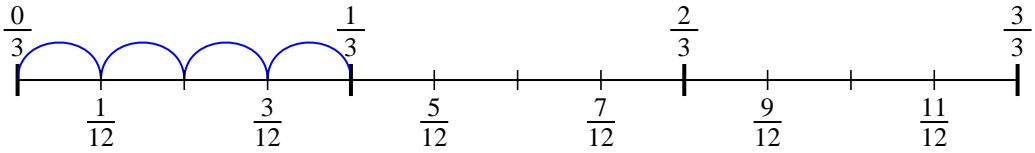

$\frac{1}{3} \div 4$

6)

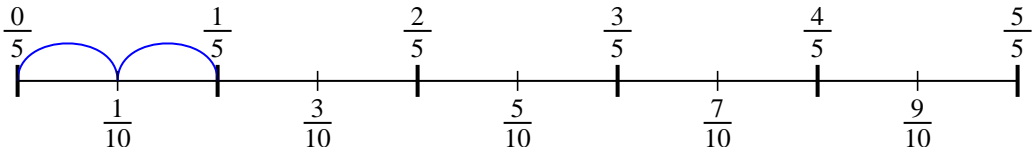

$\frac{1}{5} \div 2$

7)

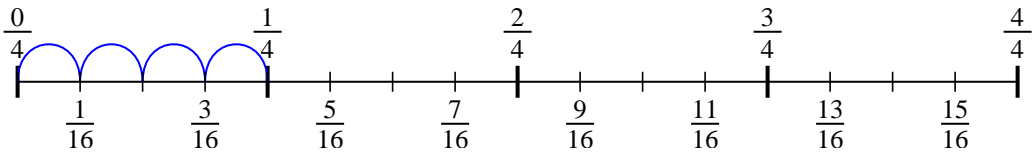

$\frac{1}{4} \div 4$

8)

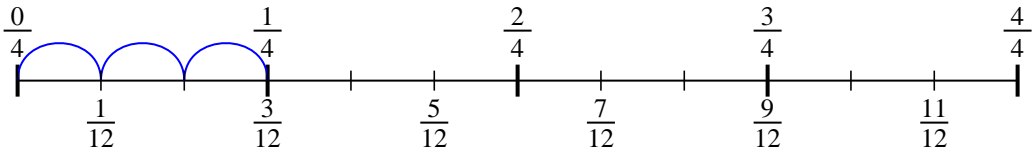

$\frac{1}{4} \div 3$

9)

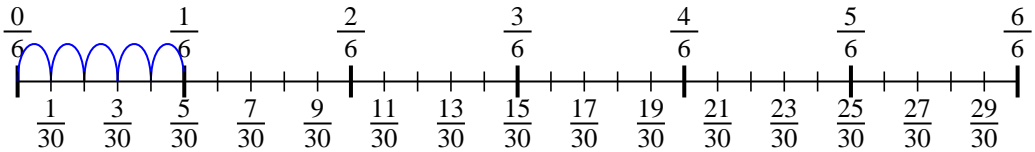

$\frac{1}{6} \div 5$

Answers

1. $\frac{1}{12}$
2. $\frac{1}{15}$
3. $\frac{1}{15}$
4. $\frac{1}{36}$
5. $\frac{1}{12}$
6. $\frac{1}{10}$
7. $\frac{1}{16}$
8. $\frac{1}{12}$
9. $\frac{1}{30}$

1-9	89	78	67	56	44	33	22	11	0

Dividing Unit Fractions with a Numberline Name:

Use the numberline to solve each problem. The first is marked for you.

$1/36$	$1/12$	$1/30$	$1/12$
$1/15$	$1/10$	$1/12$	$1/16$
$1/15$			

1)

2)

3)

4)

5)

6)

7)

8)

9)

Answers

1. _____
2. _____
3. _____
4. _____
5. _____
6. _____
7. _____
8. _____
9. _____

1-9	89	78	67	56	44	33	22	11	0

Dividing Unit Fractions with a Numberline

Name:

Use the numberline to solve each problem. The first is marked for you.

1)

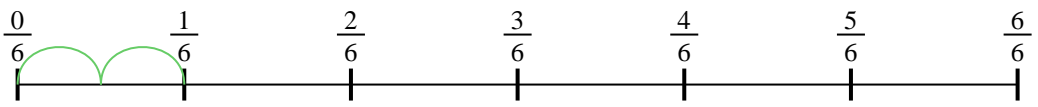

$\frac{1}{6} \div 2$

2)

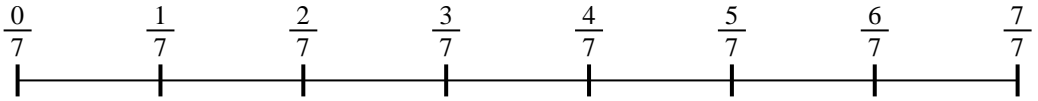

$\frac{1}{7} \div 3$

3)

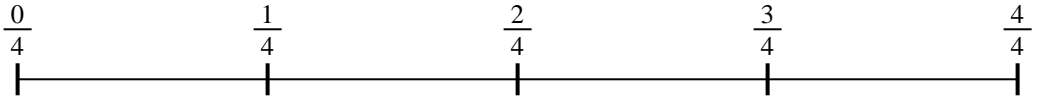

$\frac{1}{4} \div 2$

4)

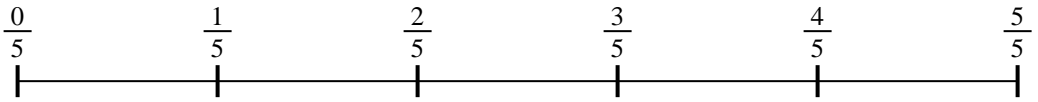

$\frac{1}{5} \div 4$

5)

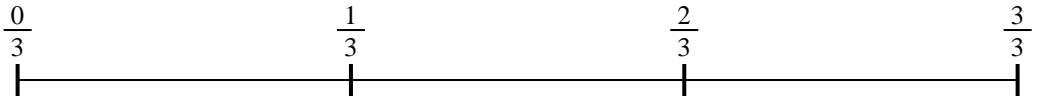

$\frac{1}{3} \div 6$

6)

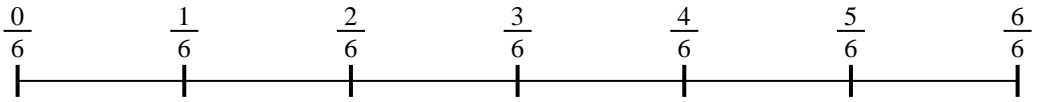

$\frac{1}{6} \div 6$

7)

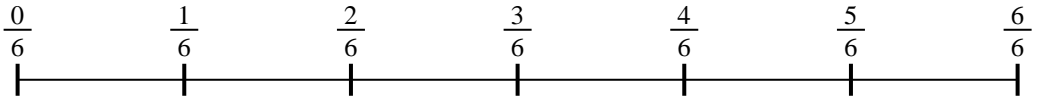

$\frac{1}{6} \div 5$

8)

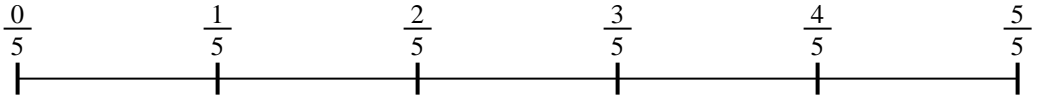

$\frac{1}{5} \div 5$

9)

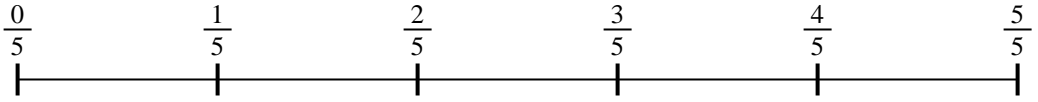

$\frac{1}{5} \div 2$

Answers

1. _____
2. _____
3. _____
4. _____
5. _____
6. _____
7. _____
8. _____
9. _____

1-9	89	78	67	56	44	33	22	11	0

Dividing Unit Fractions with a Numberline Name: **Answer Key**

Use the numberline to solve each problem. The first is marked for you.

1)

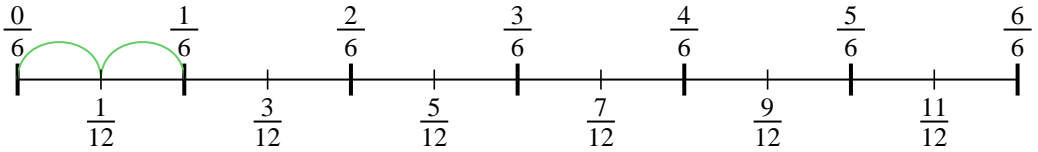

$\frac{1}{6} \div 2$

2)

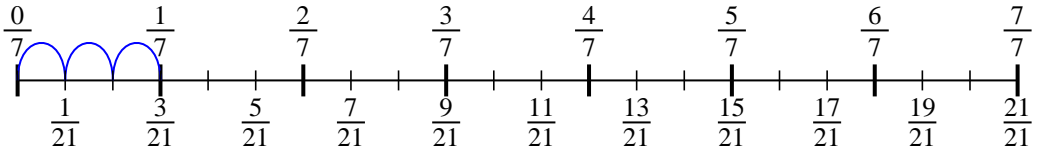

$\frac{1}{7} \div 3$

3)

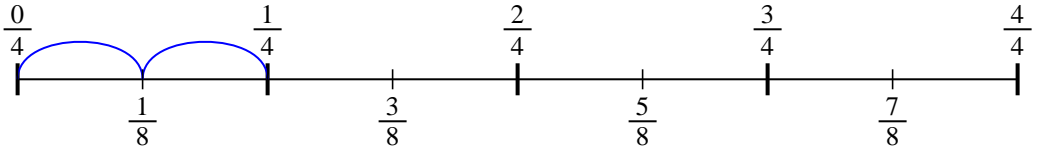

$\frac{1}{4} \div 2$

4)

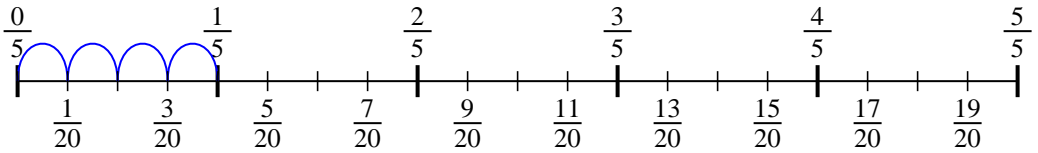

$\frac{1}{5} \div 4$

5)

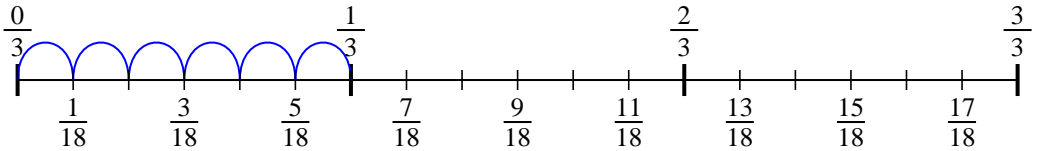

$\frac{1}{3} \div 6$

6)

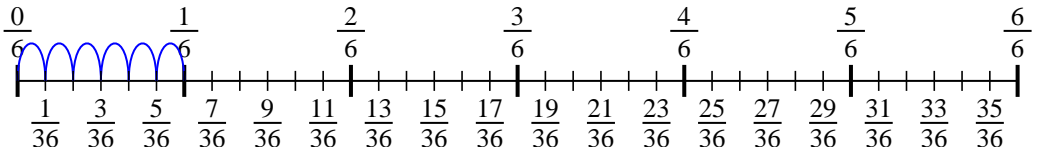

$\frac{1}{6} \div 6$

7)

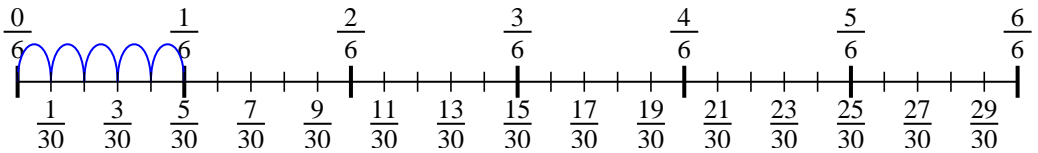

$\frac{1}{6} \div 5$

8)

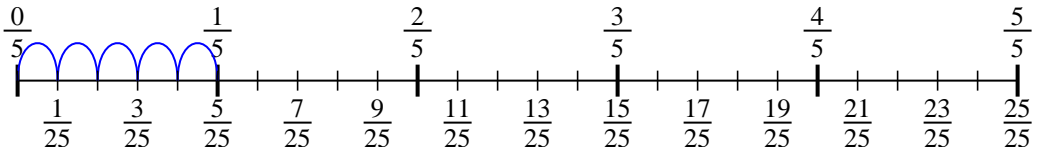

$\frac{1}{5} \div 5$

9)

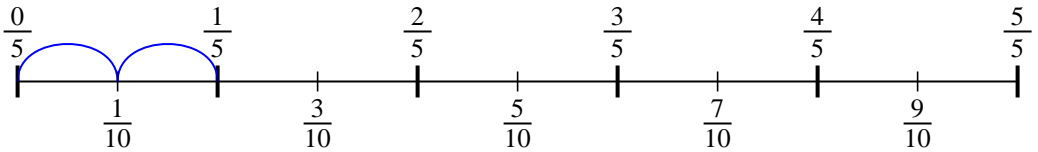

$\frac{1}{5} \div 2$

Answers

1. $\frac{1}{12}$
2. $\frac{1}{21}$
3. $\frac{1}{8}$
4. $\frac{1}{20}$
5. $\frac{1}{18}$
6. $\frac{1}{36}$
7. $\frac{1}{30}$
8. $\frac{1}{25}$
9. $\frac{1}{10}$

1-9	89	78	67	56	44	33	22	11	0

Dividing Unit Fractions with a Numberline Name:

Use the numberline to solve each problem. The first is marked for you.

$^1/_{30}$	$^1/_{12}$	$^1/_{36}$	$^1/_{21}$
$^1/_{18}$	$^1/_{25}$	$^1/_{8}$	$^1/_{20}$
$^1/_{10}$			

1)

2)

3)

4)

5)

6)

7)

8)

9)

Answers

1. _____
2. _____
3. _____
4. _____
5. _____
6. _____
7. _____
8. _____
9. _____

1-9	89	78	67	56	44	33	22	11	0